Name: _____

Write the number of items in the box below each group. Then add the groups on each row and write the total number of items in the large box.

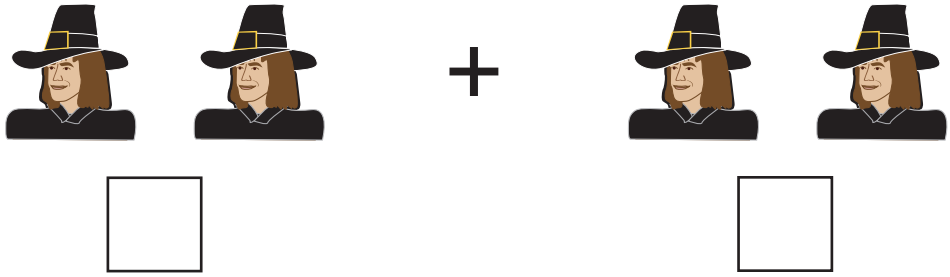

+ = ☐

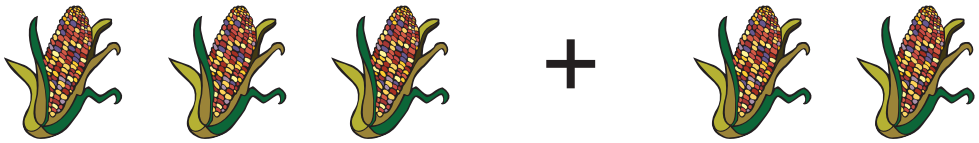

+ = ☐

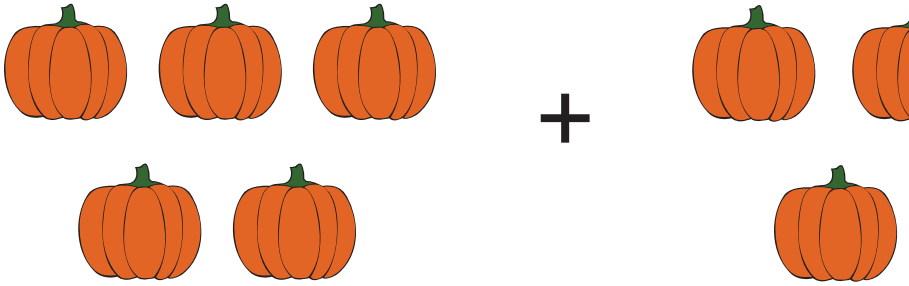

+ = ☐

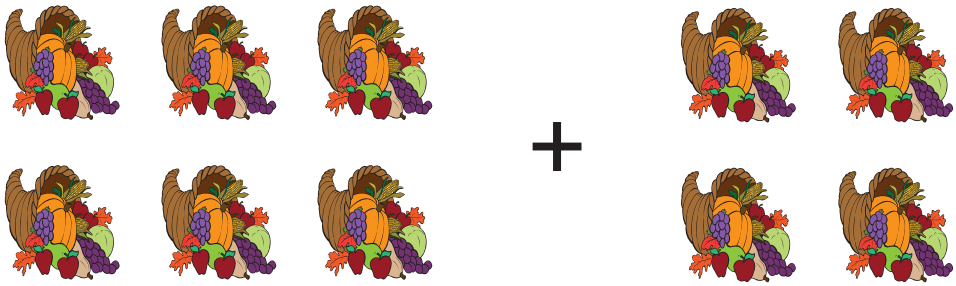

+ = ☐

© 2013 PictureBookWoman.com

Name: _____

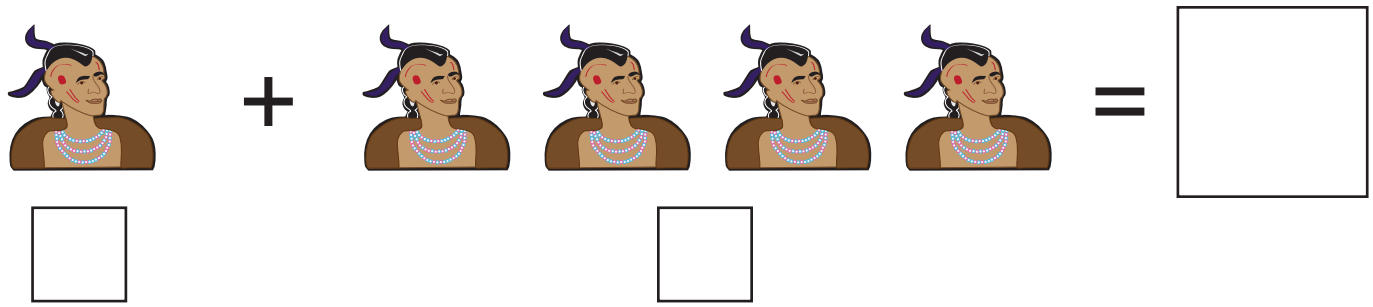

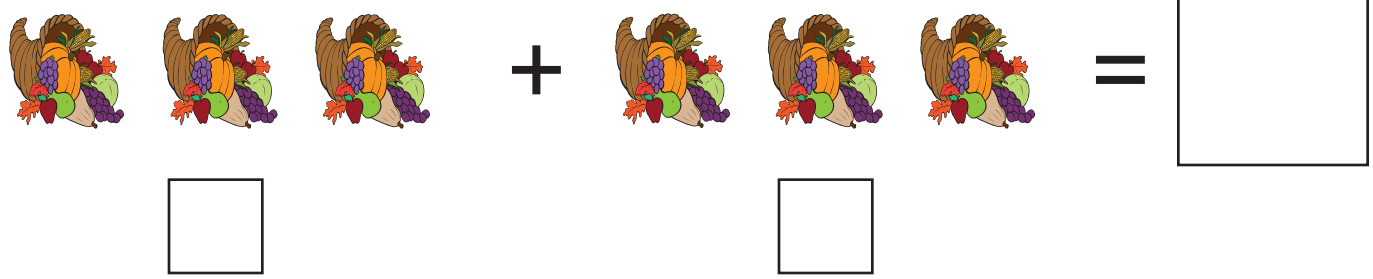

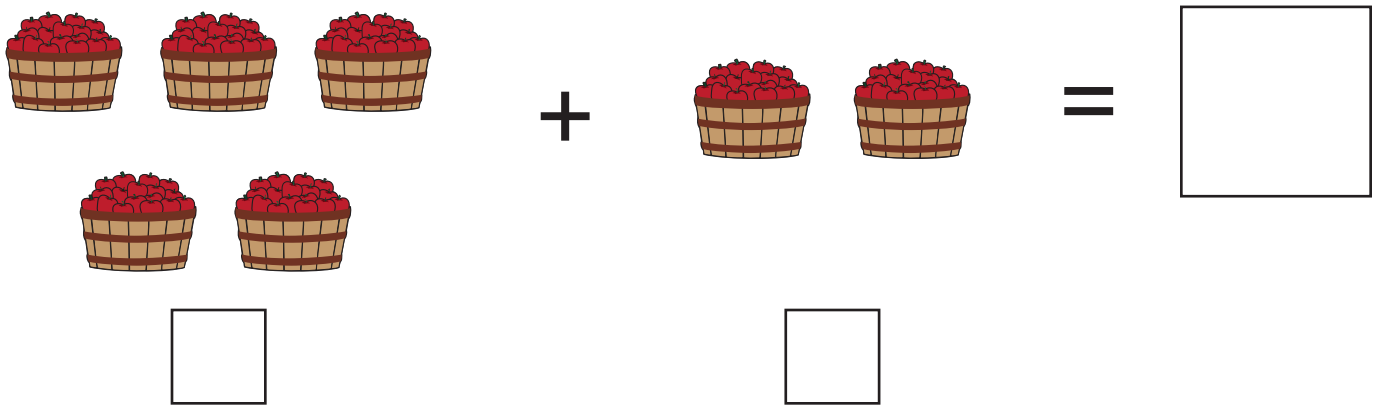

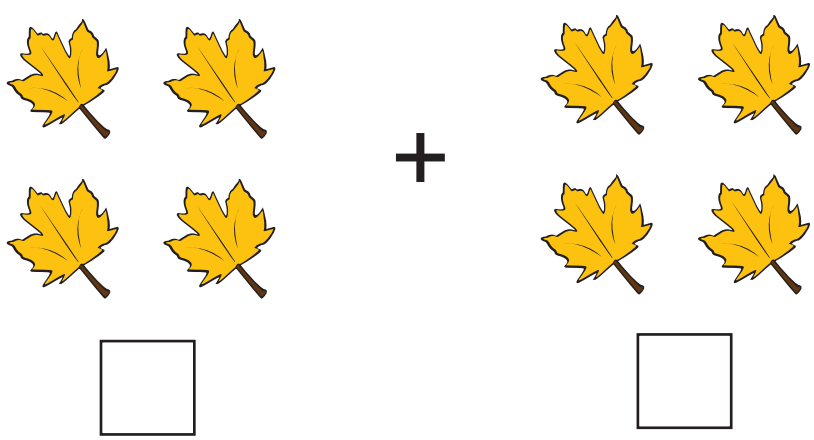

Write the number of items in the box below each group. Then add the groups on each row and write the total number of items in the large box.

© 2013 PictureBookWoman.com

Name: _____

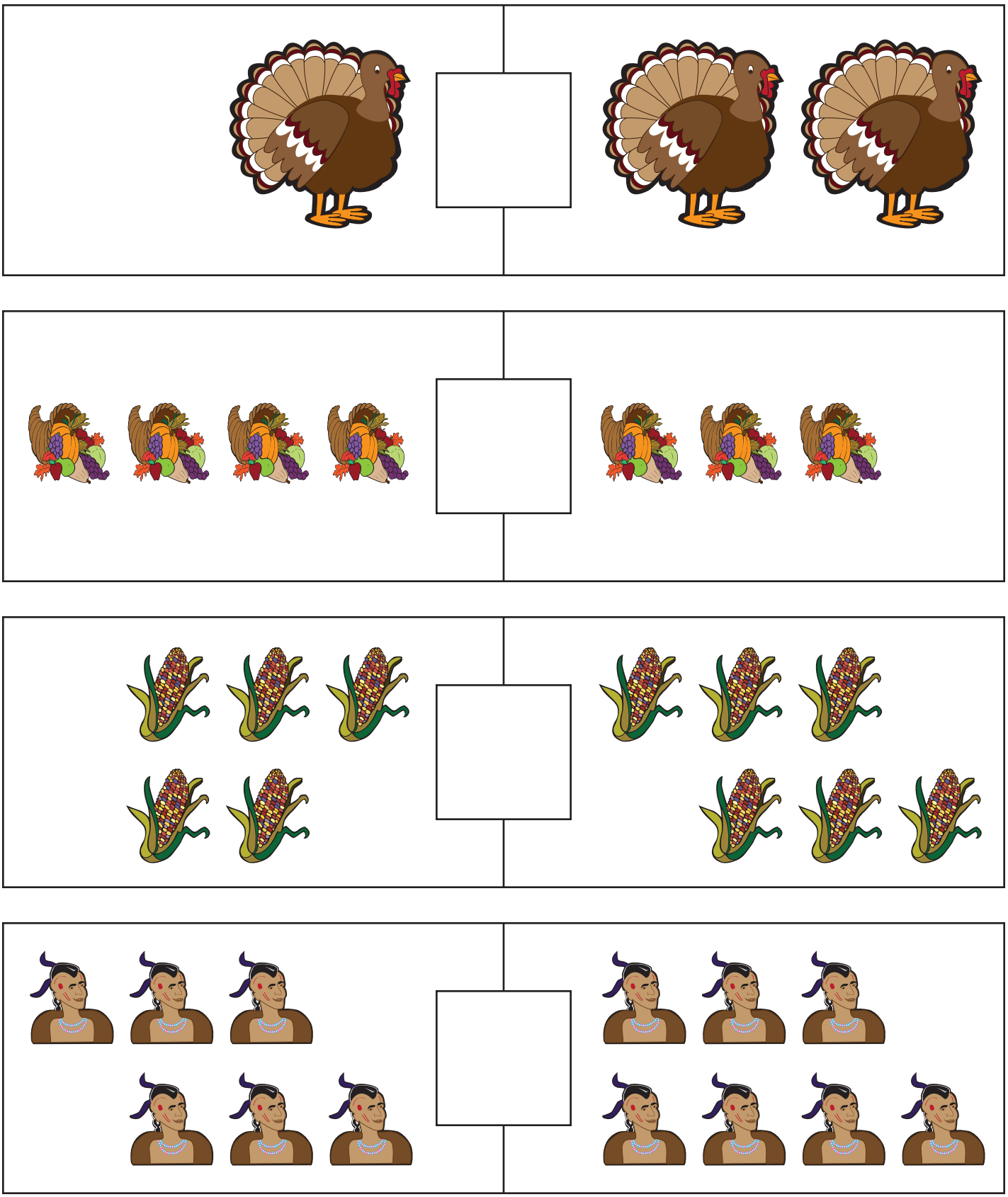

In each row count the items and put < or > in the box to indicate which side contains more items.

© 2013 PictureBookWoman.com

Name: _____

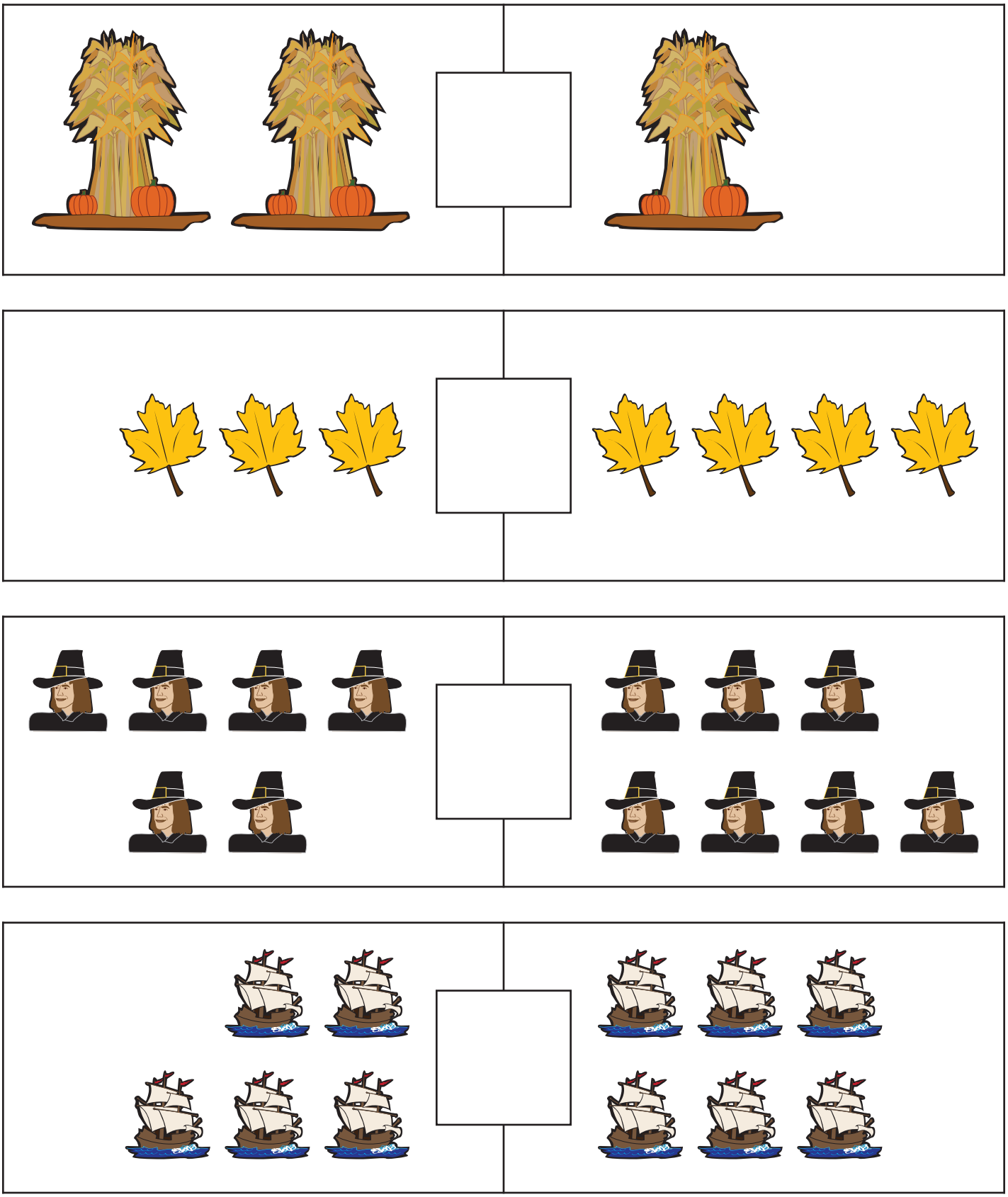

In each row count the items and put < or > in the box to indicate which side contains more items.

© 2013 PictureBookWoman.com

Name: _____

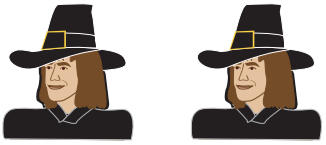

Write the number of items in the box below each group. Subtract the second group from the first on each row and write the difference in the large box.

_ 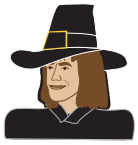 = ☐

☐ ☐

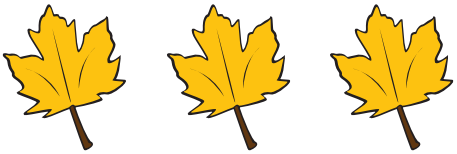

_ 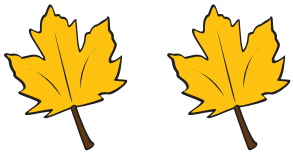 = ☐

☐ ☐

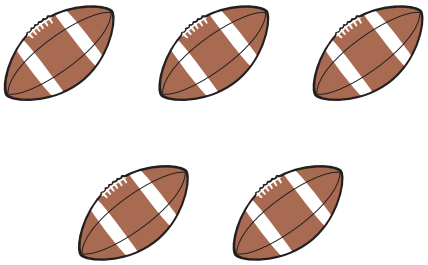

_ 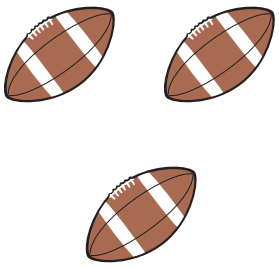 = ☐

☐ ☐

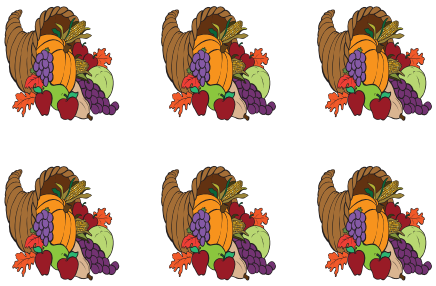

_ 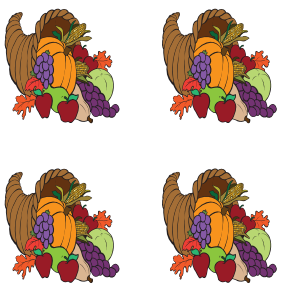 = ☐

☐ ☐

© 2013 PictureBookWoman.com

Name: _____

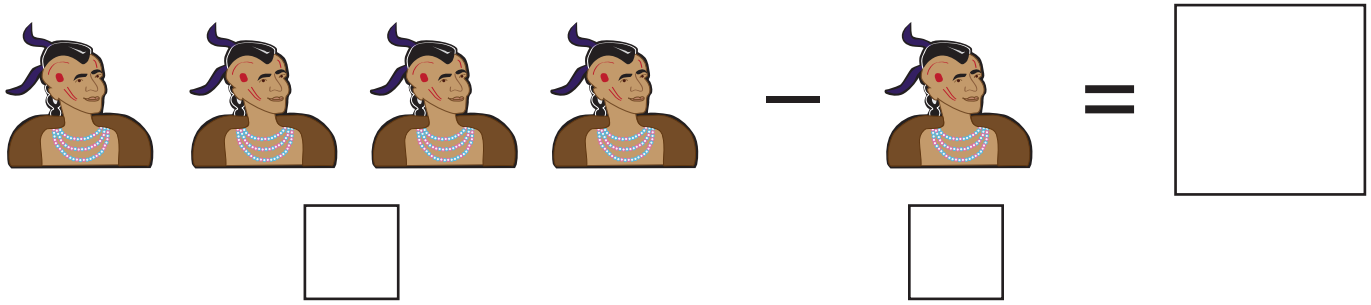

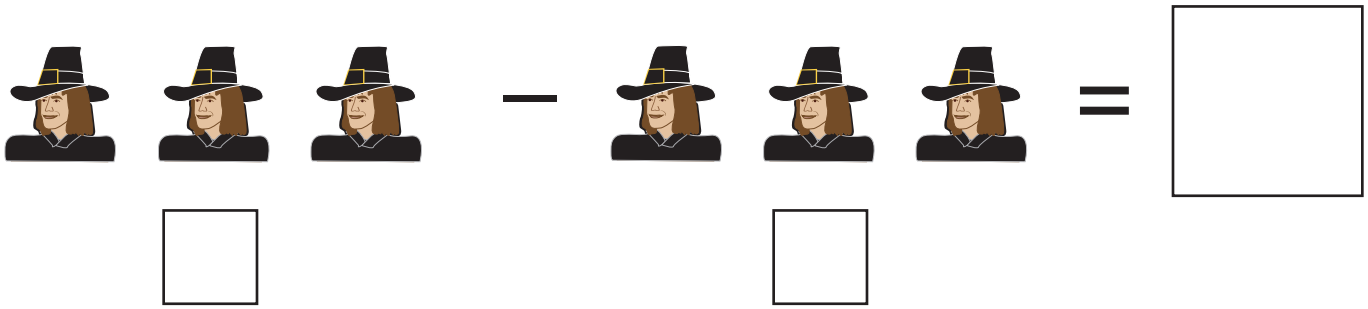

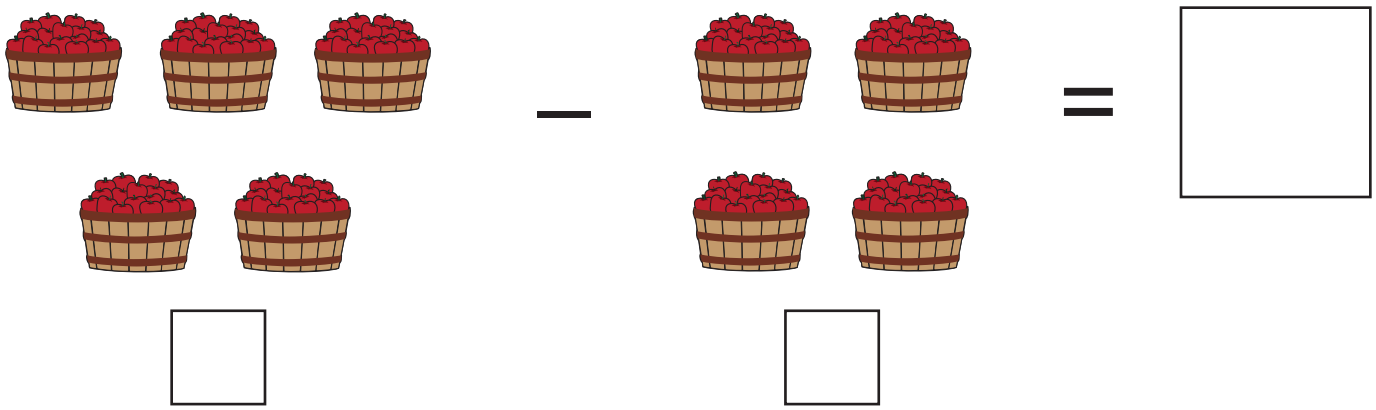

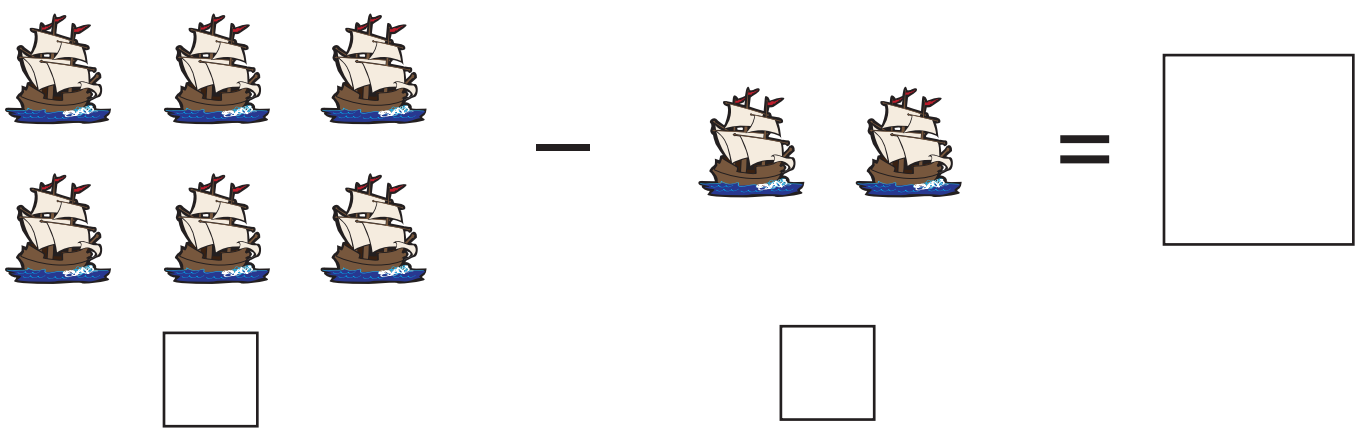

Write the number of items in the box below each group. Subtract the second group from the first on each row and write the difference in the large box.

© 2013 PictureBookWoman.com

Name: _____

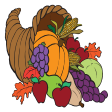

Circle the fraction that shows what part of each group of Thanksgiving items is cornucopias.

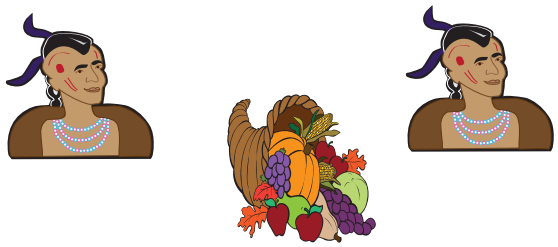

$\frac{1}{3}$ $\frac{2}{3}$ $\frac{3}{3}$

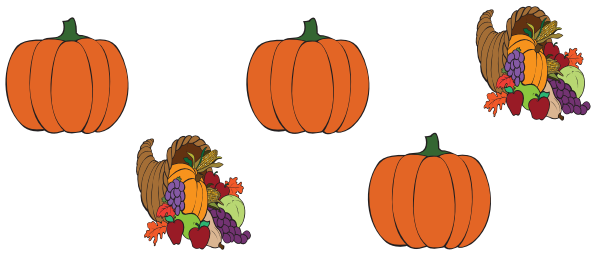

$\frac{1}{5}$ $\frac{2}{5}$ $\frac{3}{5}$

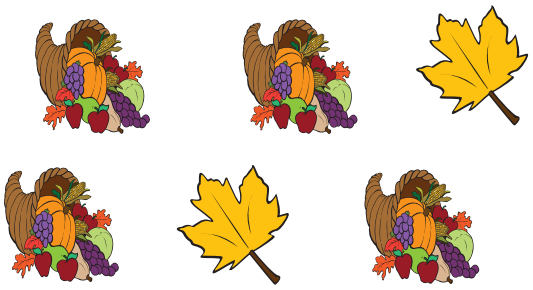

$\frac{3}{6}$ $\frac{4}{6}$ $\frac{5}{6}$

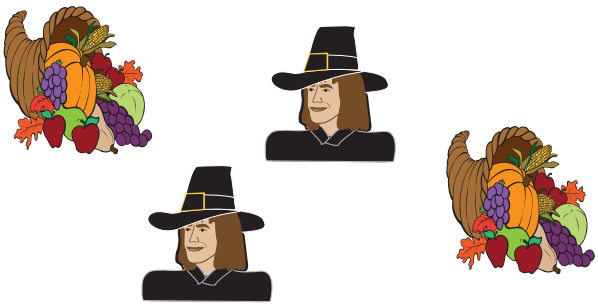

$\frac{1}{4}$ $\frac{2}{4}$ $\frac{3}{4}$

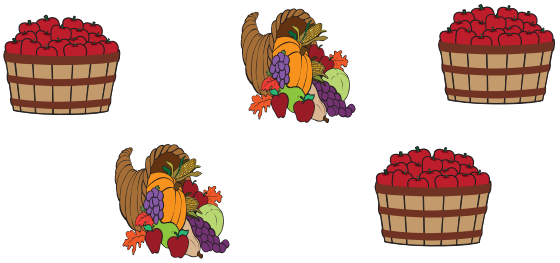

$\frac{2}{5}$ $\frac{3}{5}$ $\frac{4}{5}$

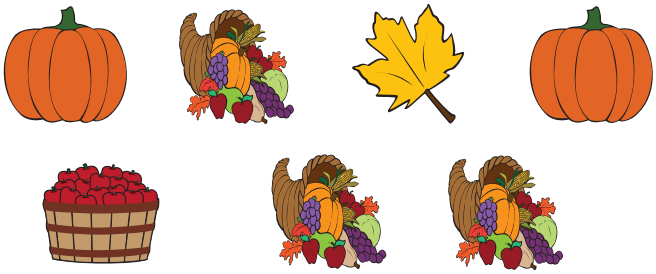

$\frac{1}{7}$ $\frac{2}{7}$ $\frac{3}{7}$

© 2013 PictureBookWoman.com

Name: _____

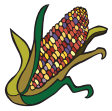

Circle the fraction that shows what part of each group of Thanksgiving items is indian corn ears.

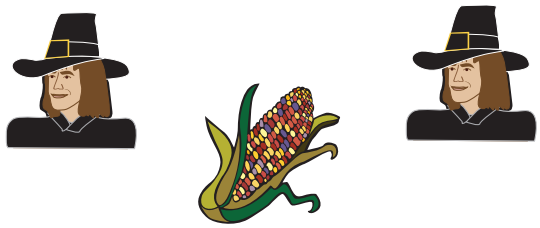

$\frac{1}{3}$ $\frac{2}{3}$ $\frac{3}{3}$

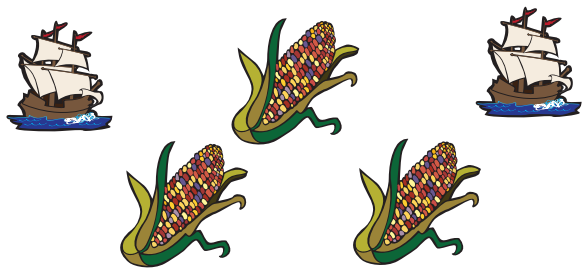

$\frac{1}{5}$ $\frac{2}{5}$ $\frac{3}{5}$

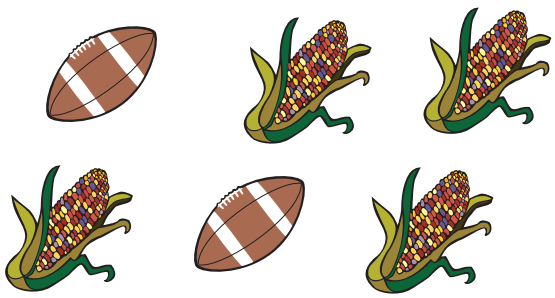

$\frac{3}{6}$ $\frac{4}{6}$ $\frac{5}{6}$

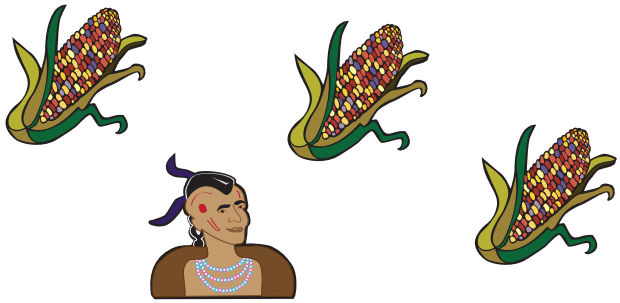

$\frac{1}{4}$ $\frac{2}{4}$ $\frac{3}{4}$

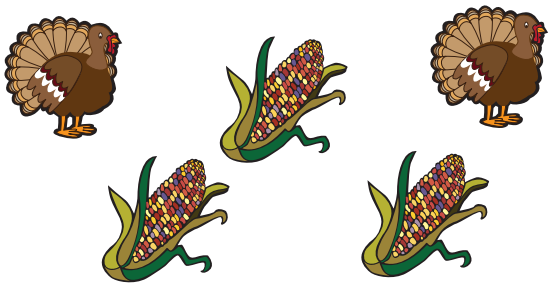

$\frac{2}{5}$ $\frac{3}{5}$ $\frac{4}{5}$

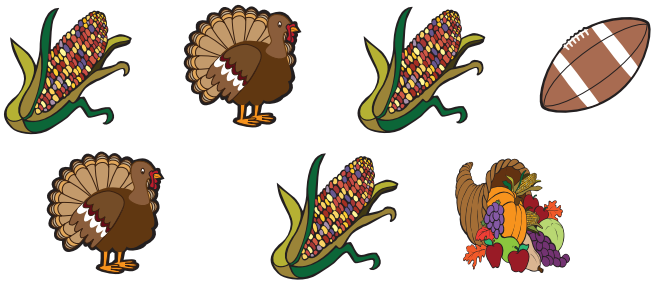

$\frac{1}{7}$ $\frac{2}{7}$ $\frac{3}{7}$

© 2013 PictureBookWoman.com